Subtraction

Name : ..... Class : .....

1 2 3 4 5 6 7 8 9 10

How many balls are left?

		Answer
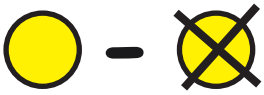	1 - 1 =	
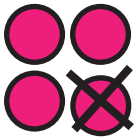	2 - 1 =	
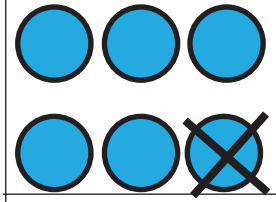	3 - 1 =	
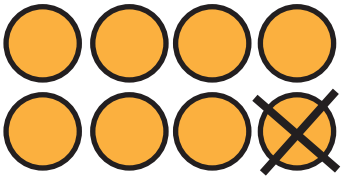	4 - 1 =	
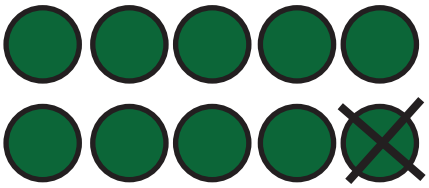	5 - 1 =	
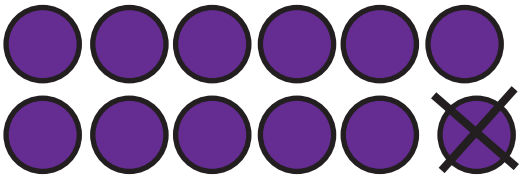	6 - 1 =	