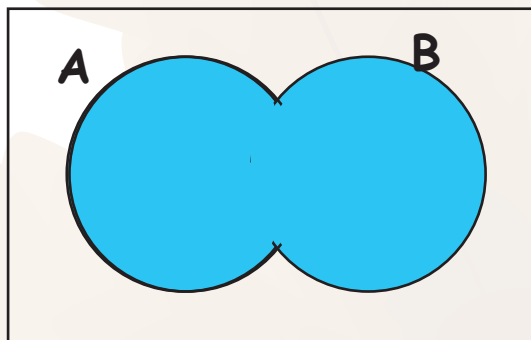




Venn diagrams

Name : Class :

What expression best suits the following venn diagrams ?



A



B

