Geometry

Name : ..... Class : .....

Score : .....

Objective : Distinguish between open and close curves

Which of the following are closed or open curves ?

1. 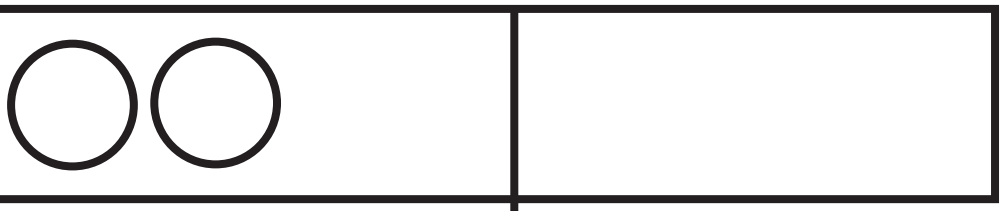

2. 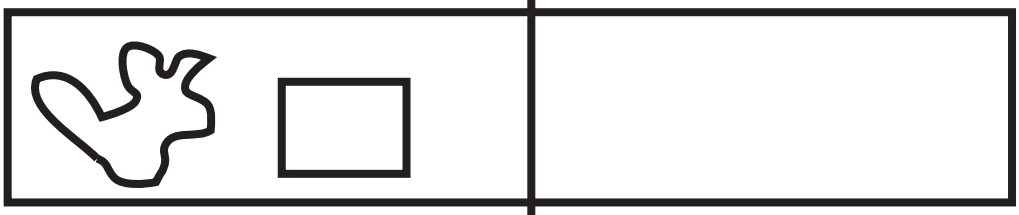

3. 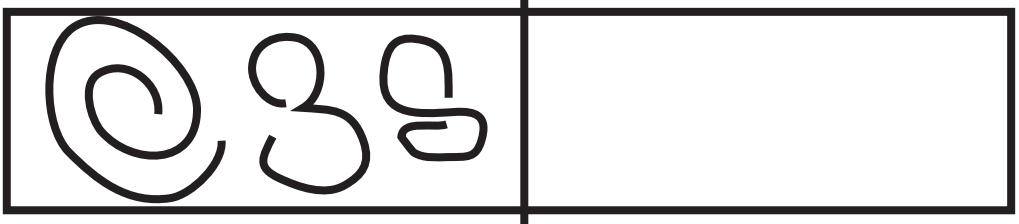

4. 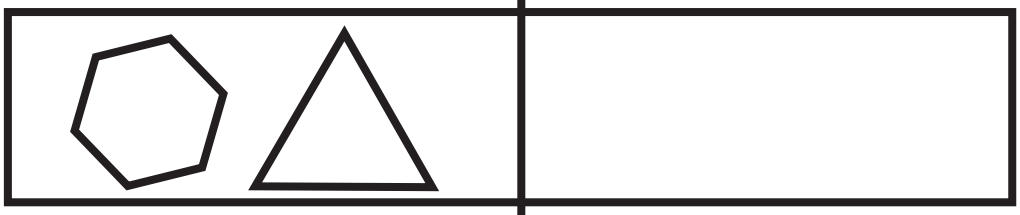

5. 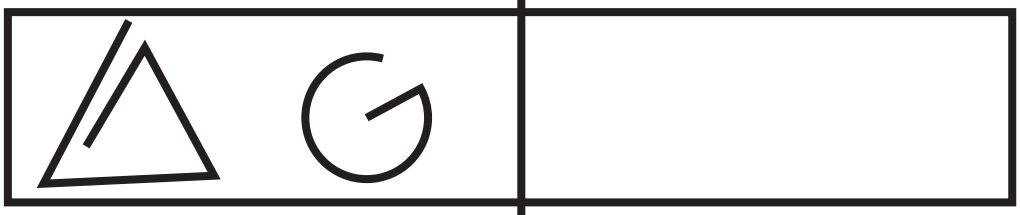

6. 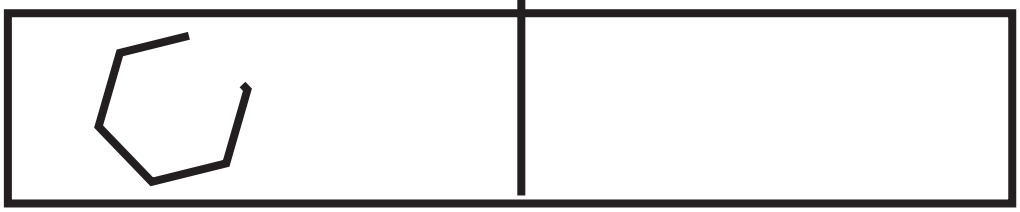

www.math4children.com

Copy rights: www.math4children.com, Authors . Mphoweh Jude & Futonge Kisito
Email : mphowehnzembayie@gmail.com

Geometry

Name : ..... Class : .....

Score : ..... Answers

Objective : Distinguish between open and close curves

Which of the following are closed or open curves ?

1.	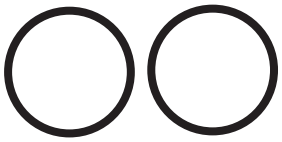	Closed
2.	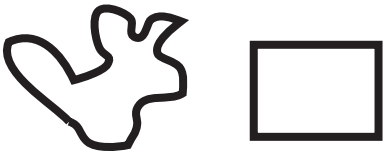	Closed
3.	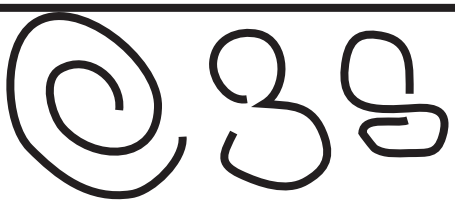	open
4.	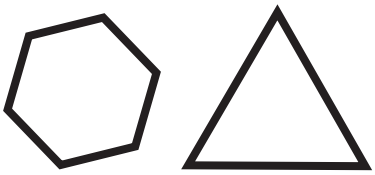	Closed
5.	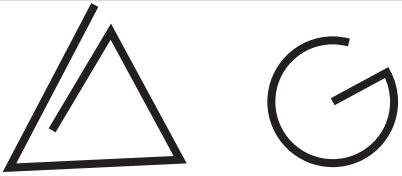	open
6.	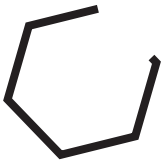	open

Copy rights: www.math4children.com, Authors . Mphoweh Jude & Futonge Kisito
Email : mphowehnzembayie@gmail.com