Name: Class:

TIME

Draw the clock hands to show the passage of time.

1.

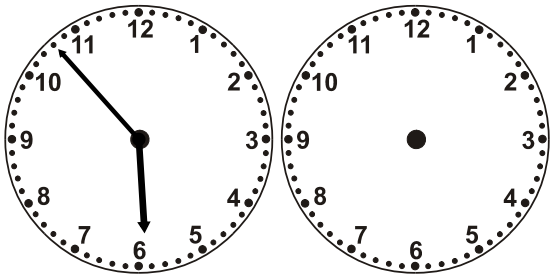

What time will it be in 4 hours 53 minutes?

2.

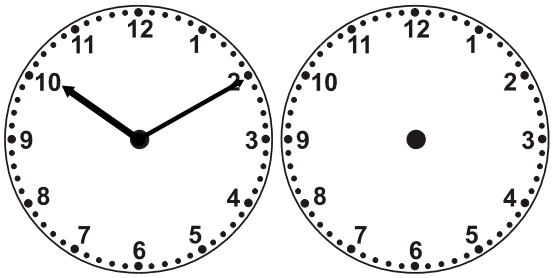

What time will it be in 5 hours 51 minutes?

3.

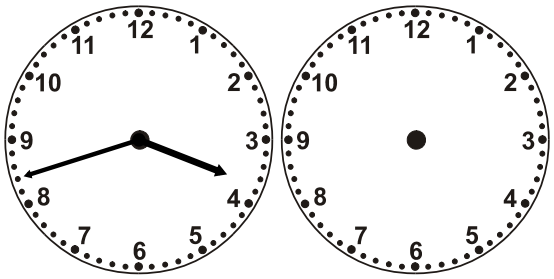

What time will it be in 5 hours 44 minutes?

4.

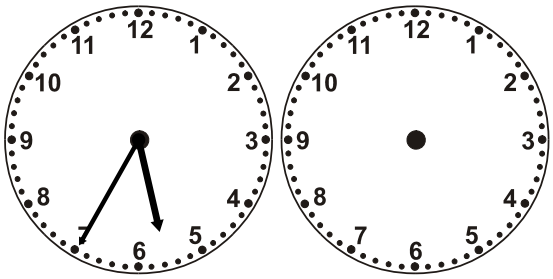

What time will it be in 1 hour 26 minutes?

5.

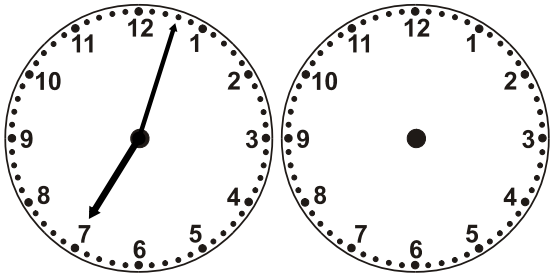

What time will it be in 2 hours 44 minutes?

6.

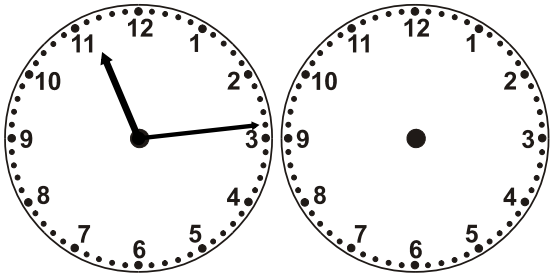

What time will it be in 3 hours 46 minutes?

7.

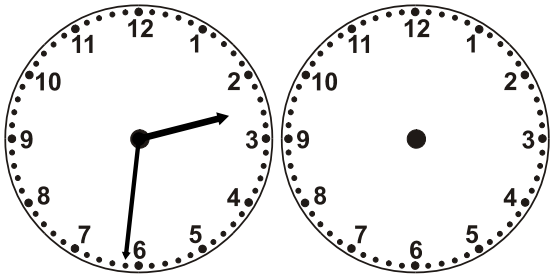

What time will it be in 3 hours 11 minutes?

8.

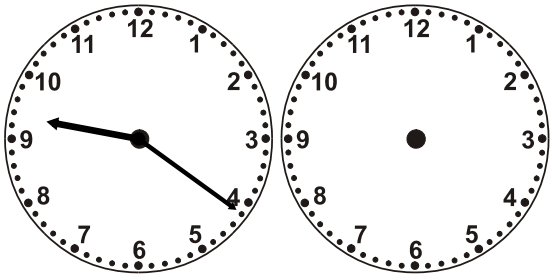

What time will it be in 1 hour 8 minutes?

Name: Class:

TIME

Draw the clock hands to show the passage of time.

1.

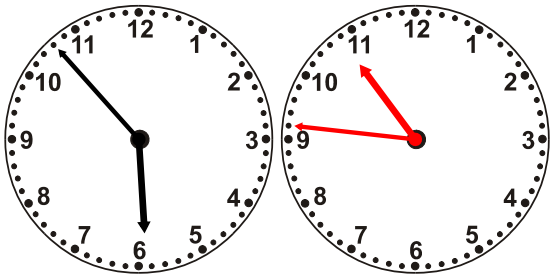

What time will it be in 4 hours 53 minutes?

2.

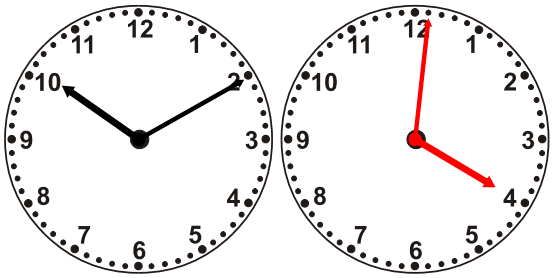

What time will it be in 5 hours 51 minutes?

3.

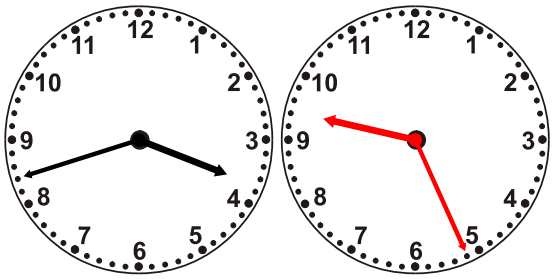

What time will it be in 5 hours 44 minutes?

4.

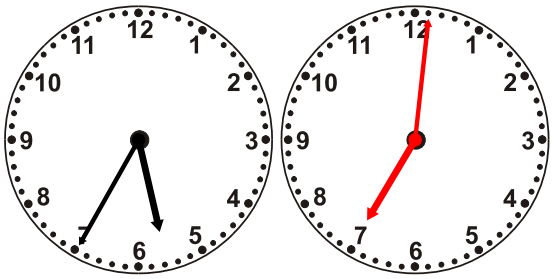

What time will it be in 1 hour 26 minutes?

5.

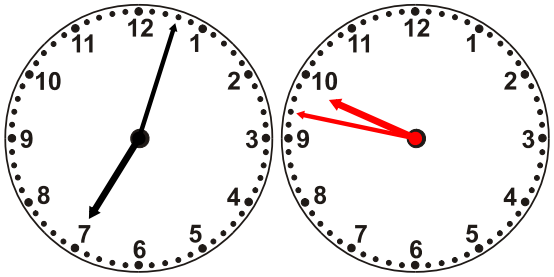

What time will it be in 2 hours 44 minutes?

6.

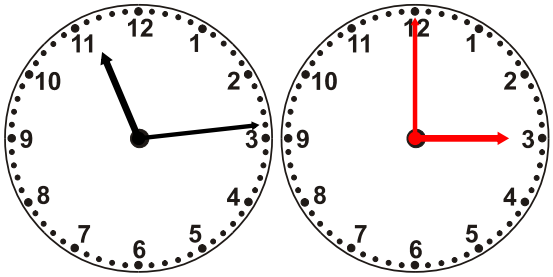

What time will it be in 3 hours 46 minutes?

7.

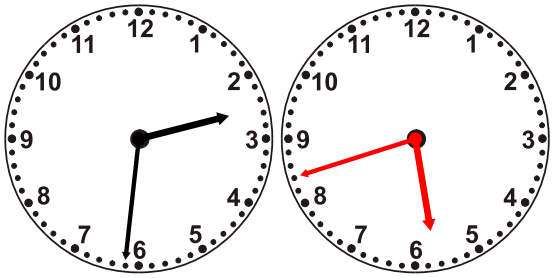

What time will it be in 3 hours 11 minutes?

8.

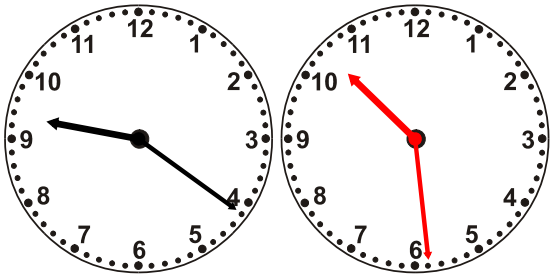

What time will it be in 1 hour 8 minutes?