Comparisons

Name : ..... Class : .....

Score : .....

Objective : Be able to compare between two items; either being more or less.

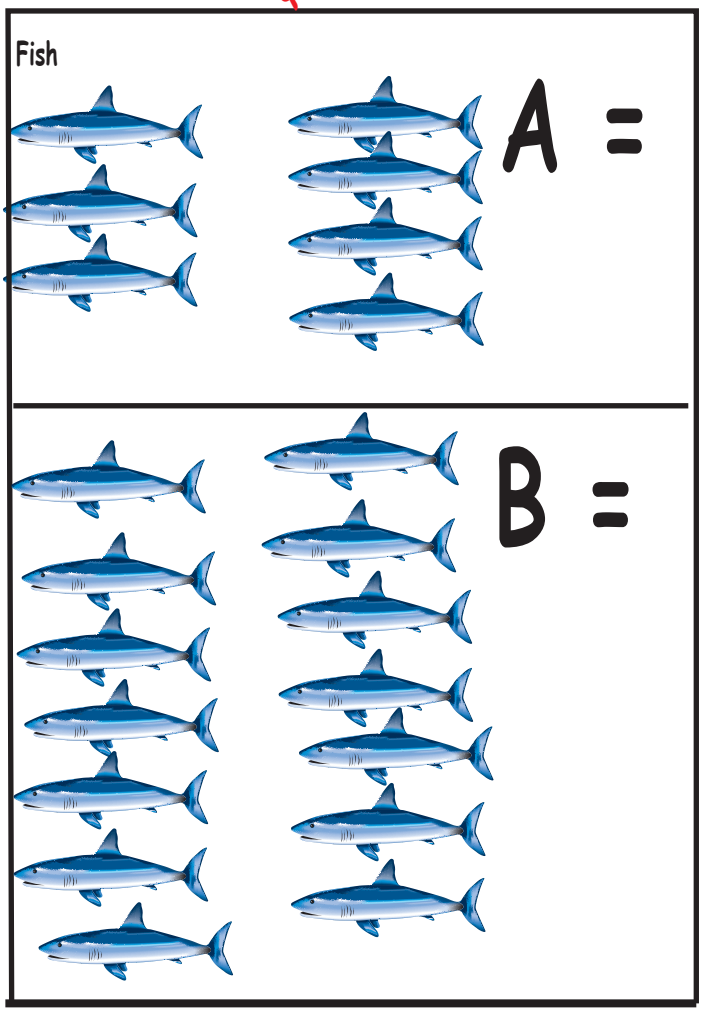

Which of the two boxes has more or less fish? Write A or B in the answer column. Also count and write down the number of fish in A and B

Questions

Answer

More
Less

Remarks

Total

www.math4children.com

Copy rights: www.math4children.com, Authors . Mphoweh Jude & Futonge Kisito
Email : mphowehnzembayie@gmail.com