Greater than - less than

Name : ..... Class : .....

Score : ..... Remark :.....

Greater than > Less than <

Insert the correct signs in the following

1.	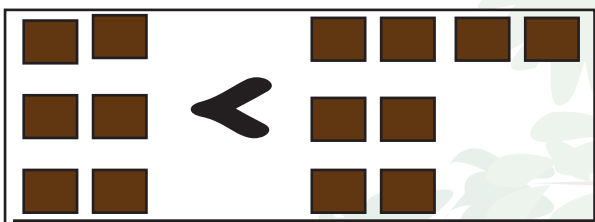	6 < 8	6 is less than 8
2.	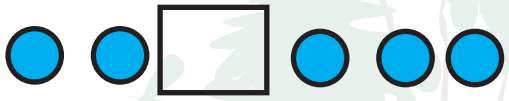	2 ☐ 3	
3.	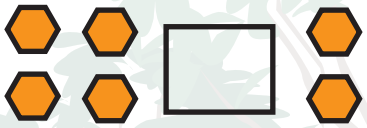	4 ☐ 2	
4.	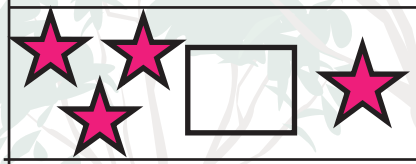	3 ☐ 1	
5.	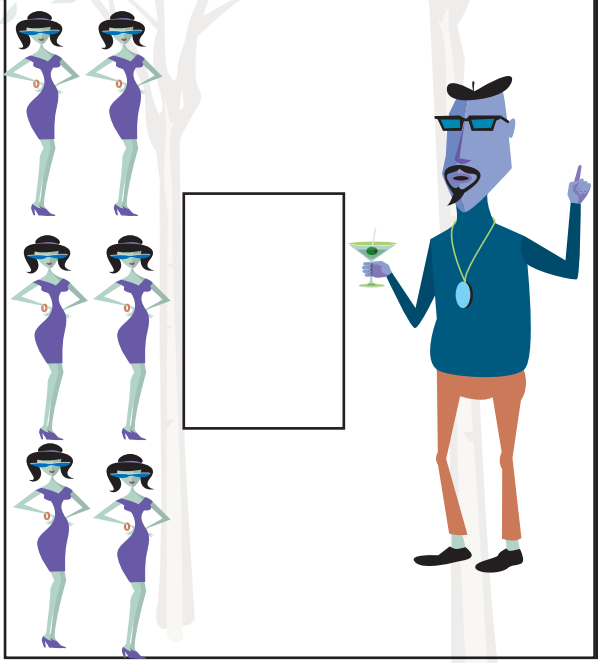	6 ☐ 1	

Copy rights: www.math4children.com, Authors . Mphoweh Jude & Futonge Kisito

Email : mphowehnzembayie@gmail.com